Hoeveel eieren liggen er in de nesten?

1 2 3 4 5 6 7 8 9 10 11 12

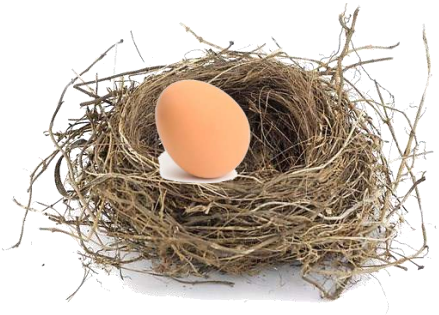 + 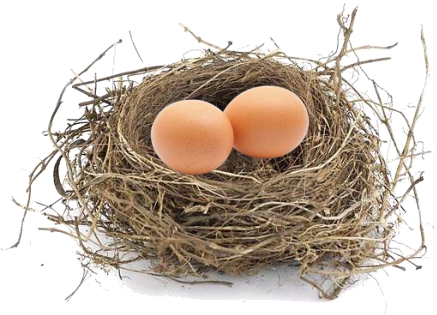 .....

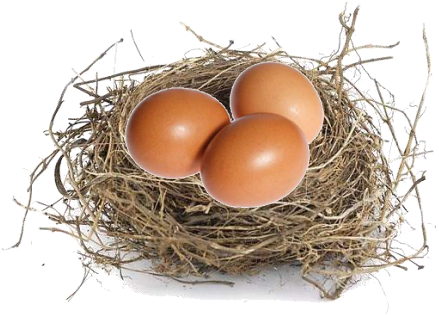 + 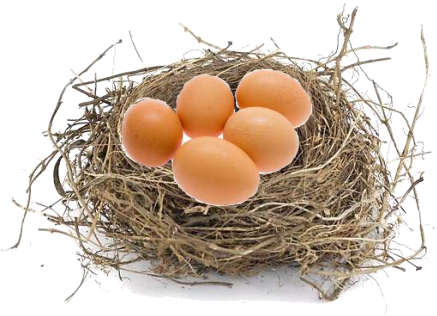 .....

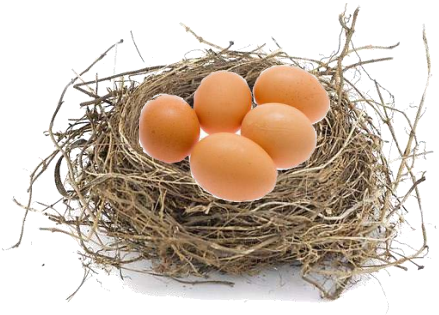 + 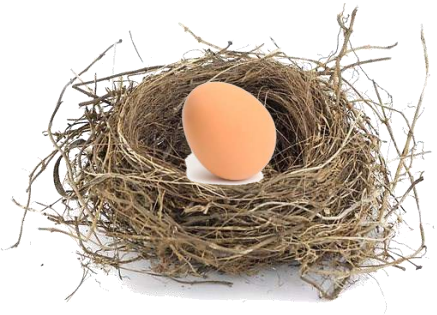 .....

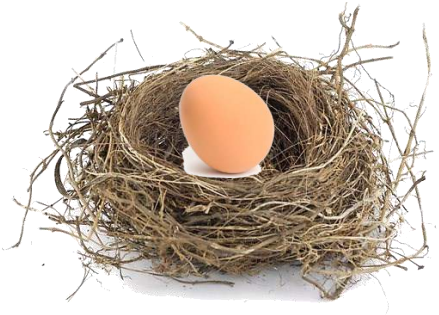 + 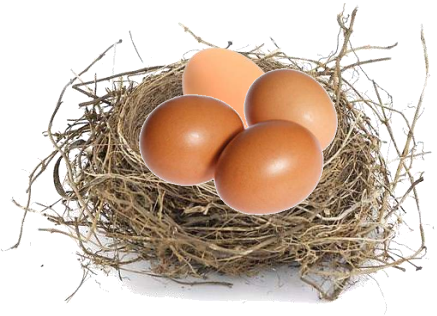 .....

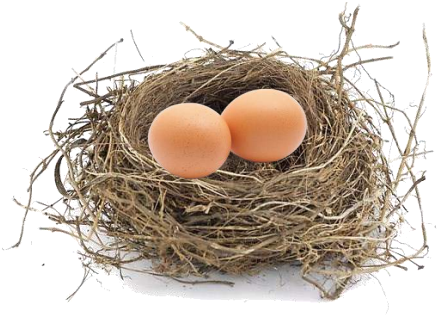 + 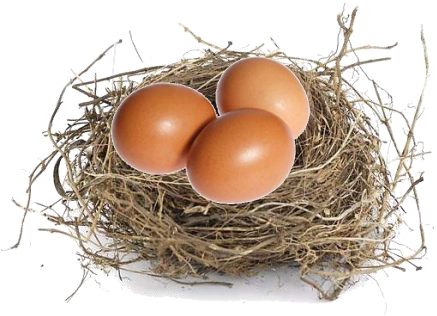 .....

Hoeveel eieren liggen er in de nesten?

1 2 3 4 5 6 7 8 9 10 11 12

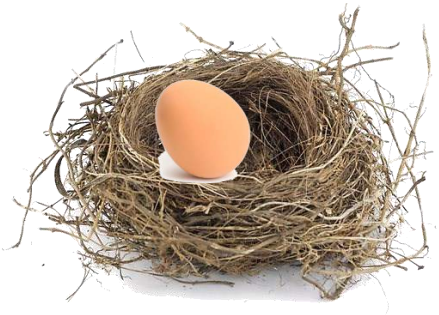
+
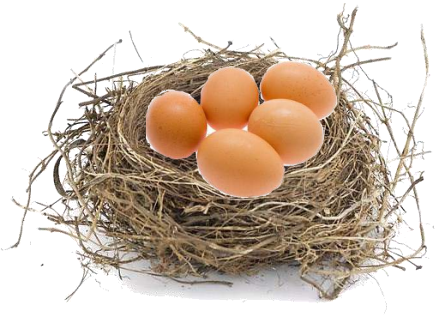

....

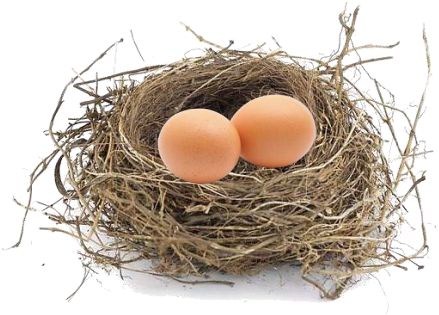
+
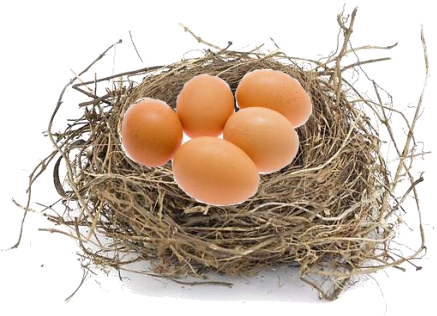

....

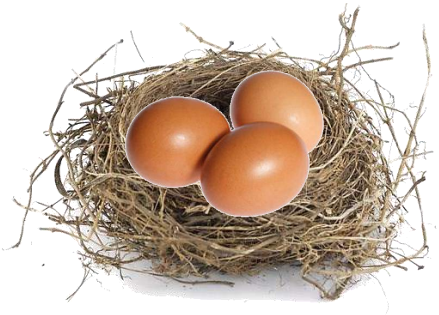
+
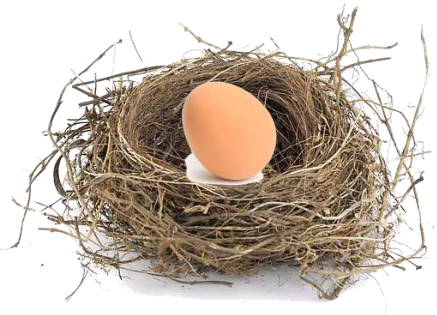

....

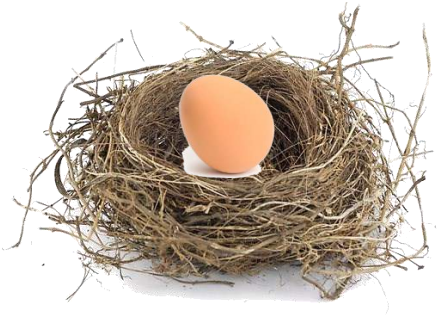
+
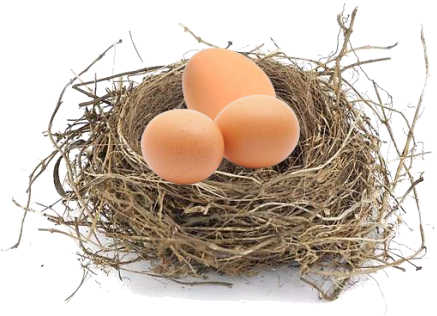

....

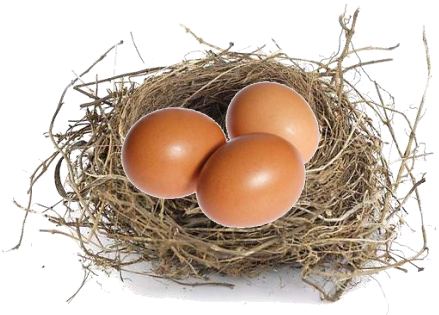
+
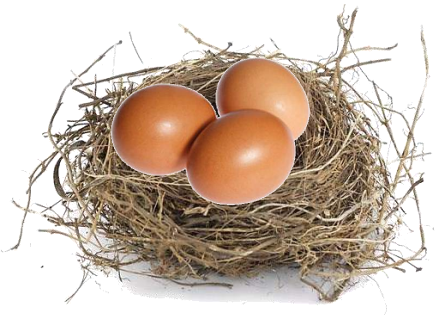

....

Hoeveel eieren liggen er in de nesten?

1 2 3 4 5 6 7 8 9 10 11 12

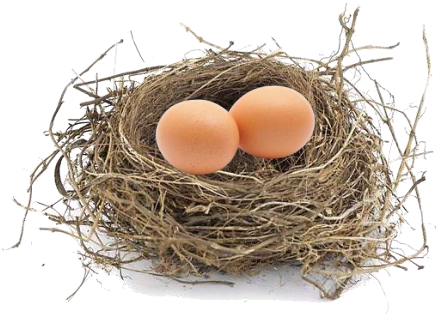 + 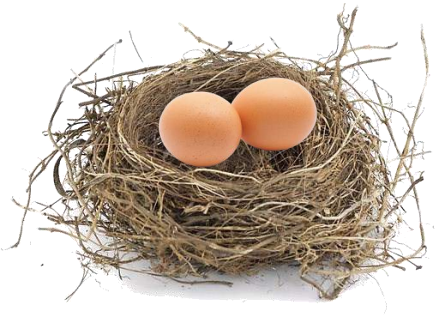 .....

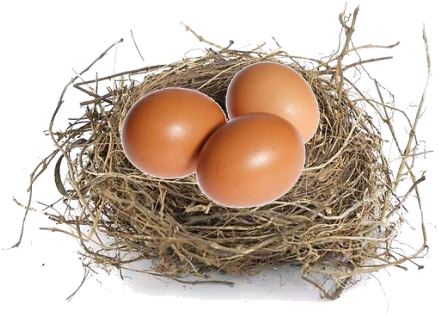 + 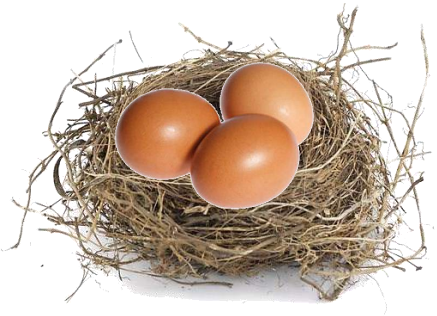 .....

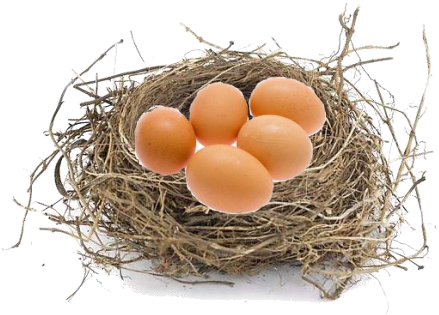 + 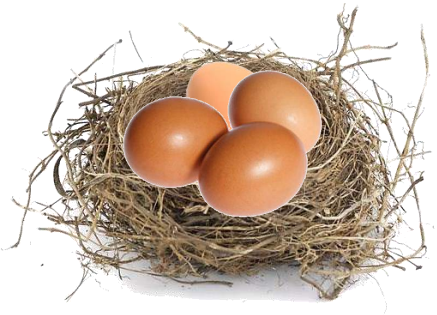 .....

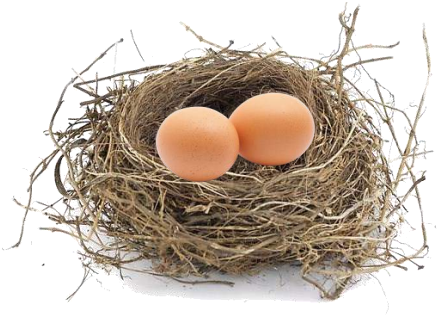 + 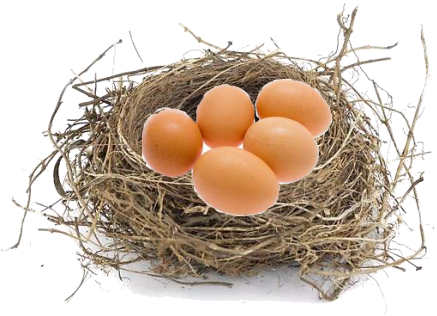 .....

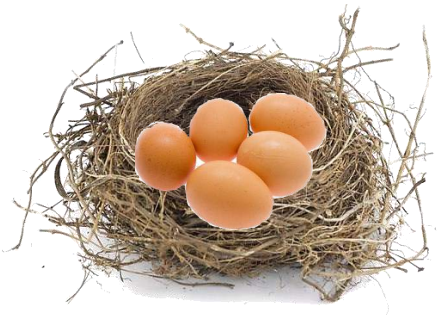 + 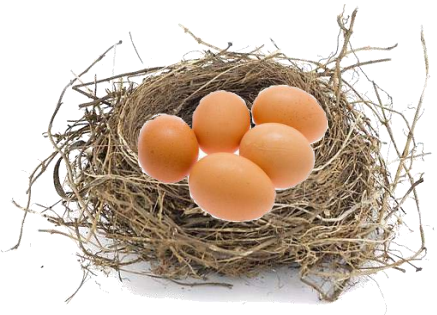 .....

Hoeveel eieren liggen er in de nesten?

1 2 3 4 5 6 7 8 9 10 11 12

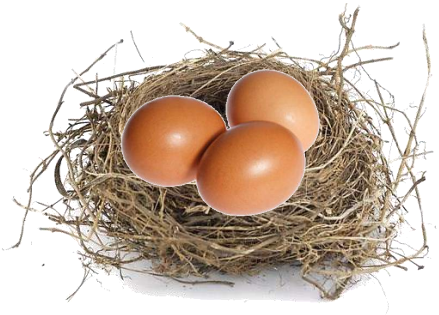 + 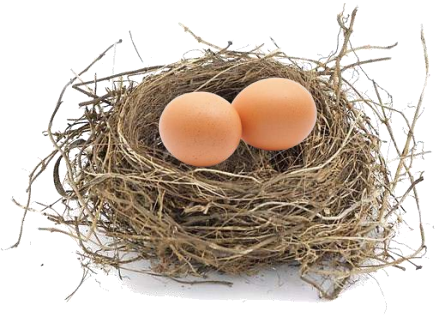 ....

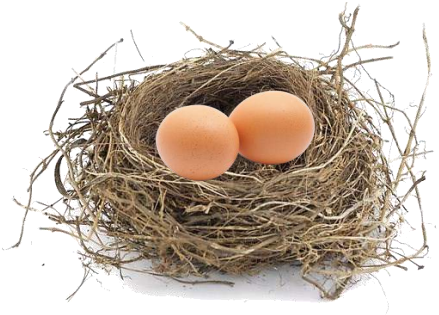 + 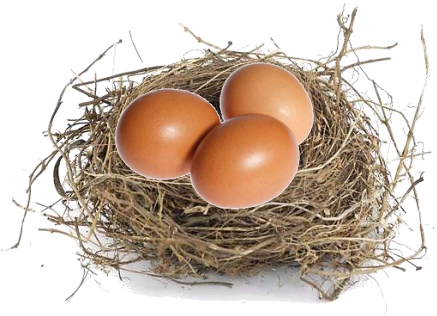 ....

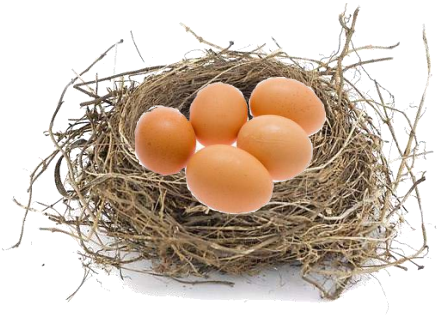 + 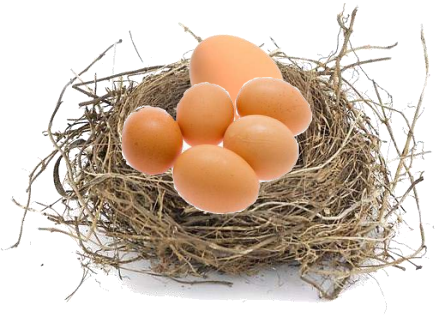 ....

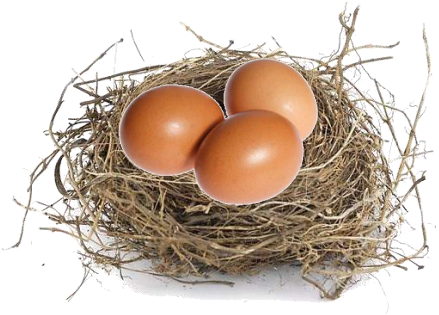 + 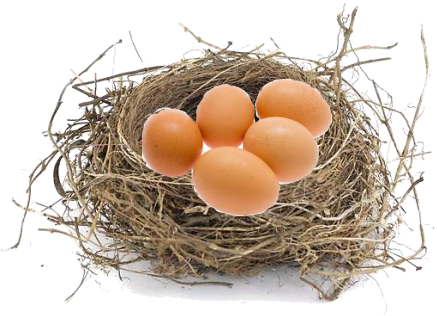 ....

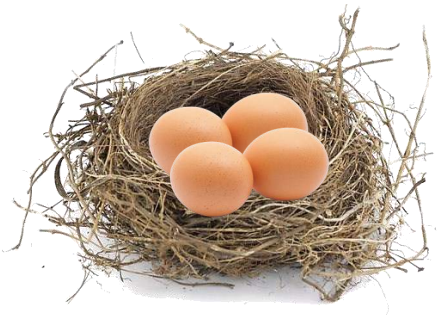 + 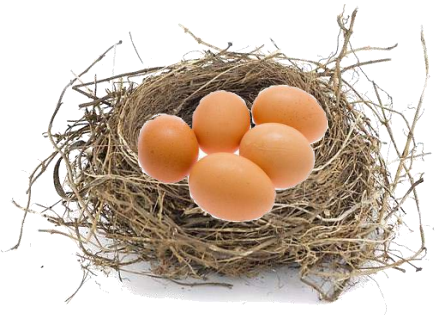 ....